Animal Matters

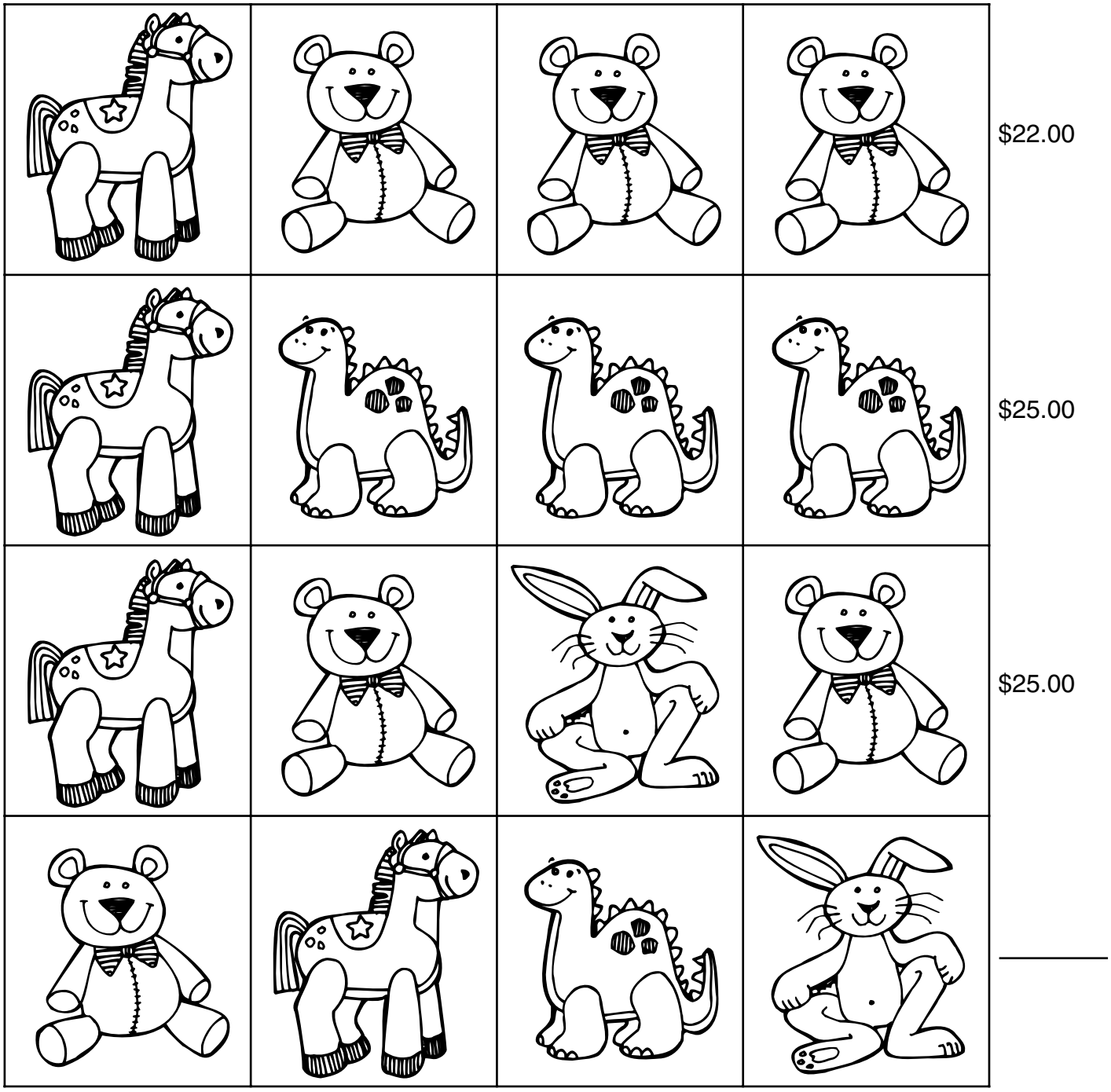

Each of the stuffed animals has a different value and the sum of each row and column is given, except for the last two. Can you determine the value of each animal and then find the two missing sums?

by Sherry Timberman

Answer:
bottom row = $26.00
last column = $24.00

This page was taken from our magazine Above & Beyond Issue 9. ©2004 Menagerie Publishing, Inc.
User is granted permission to reproduce this page for educational purposes only.